Trigonometry Practice-Makes-Perfect Help Sheet — Part II

Find each unknown quantity '?' for each of these right triangles.
Note: the drawings are *not* to scale.

1.

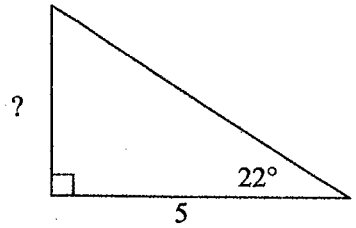

2.

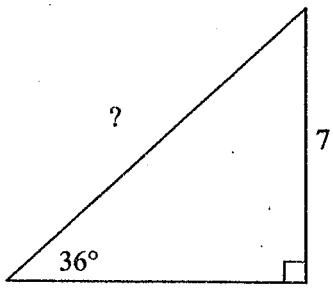

3.

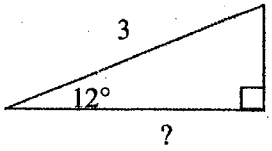

4.

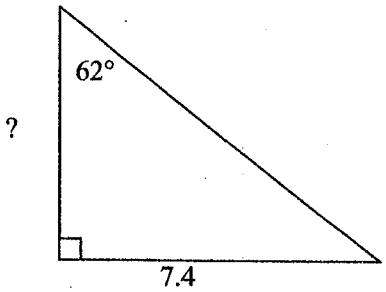

5.

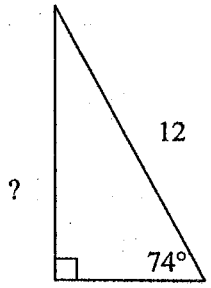

6.

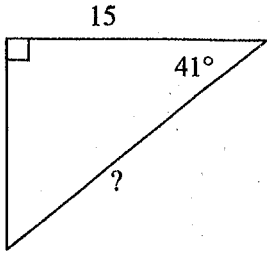

7.

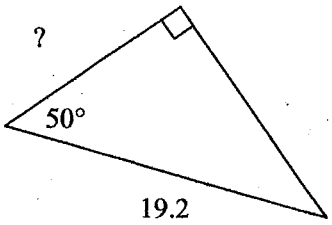

8.

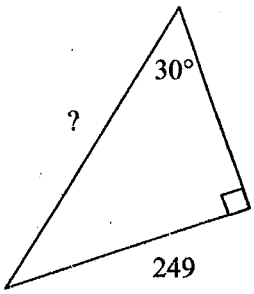

9.

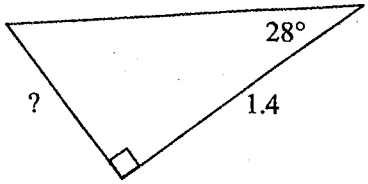

Answers: